Translation

Name:	Class:	Date:

Mark	/ 10	%

1)

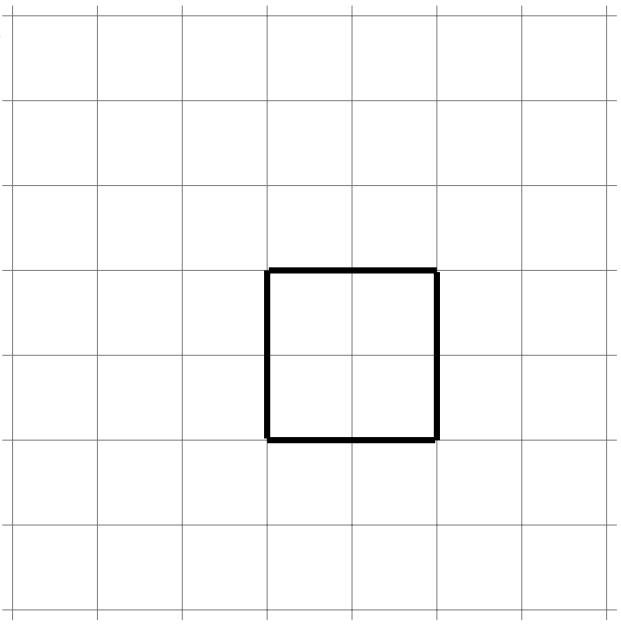

Translate the shape 1 box to the left .

[1]

2)

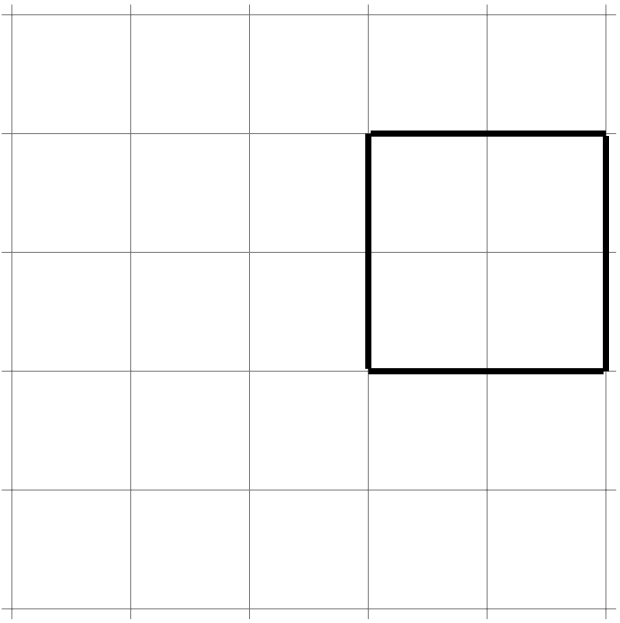

Translate the shape 2 boxes down.

[1]

Copyright Mathster.com 2014. Licensed by Your School with permission to redistribute

3)

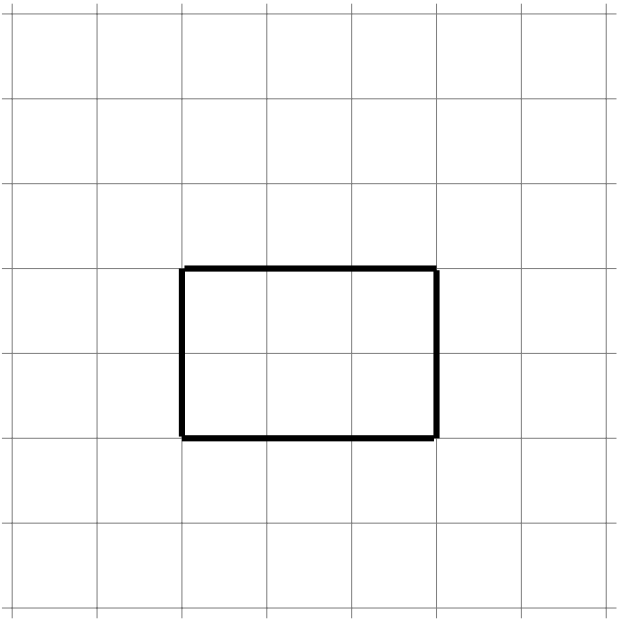

Translate the shape 2 boxes to the left .

[1]

4)

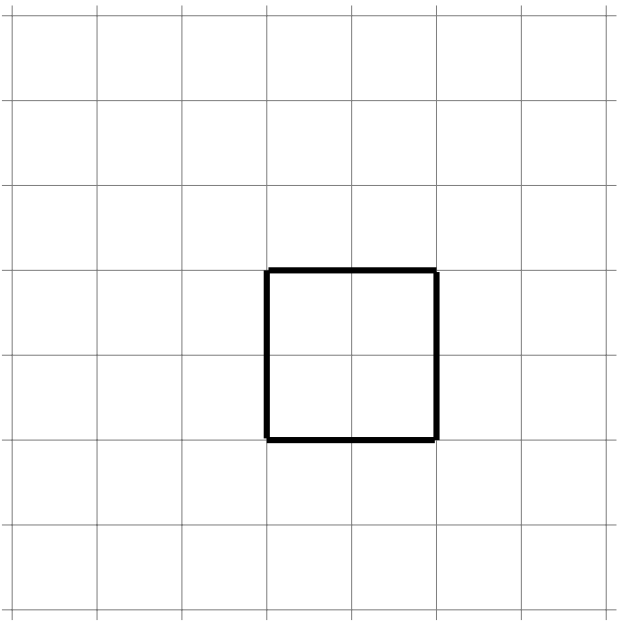

Translate the shape 2 boxes to the left and 1 box down.

[1]

Copyright Mathster.com 2014. Licensed by Your School with permission to redistribute

5)

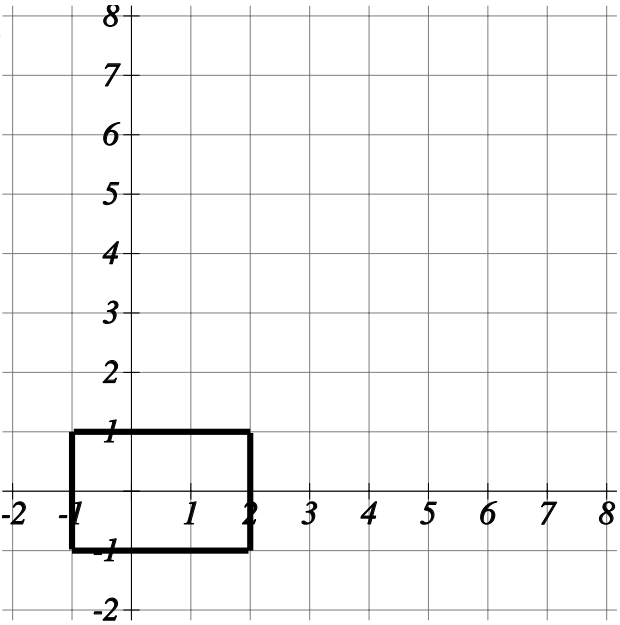

Translate the shape 5 boxes to the right .

[1]

6)

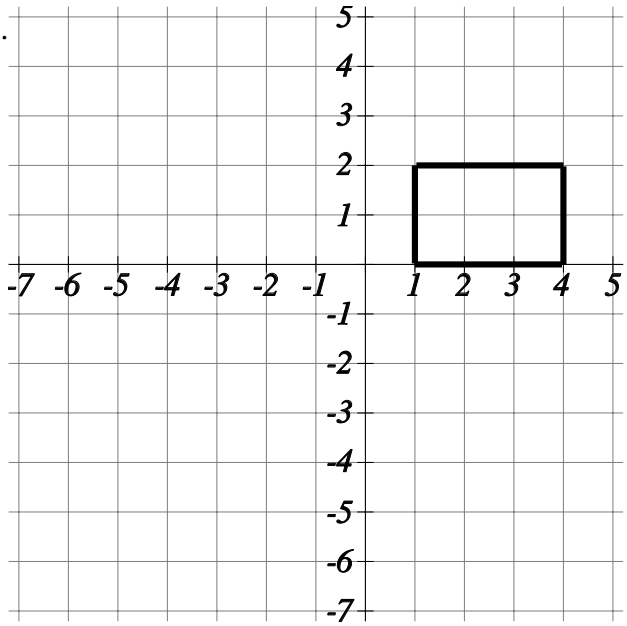

Translate the shape 6 boxes down.

[1]

Copyright Mathster.com 2014. Licensed by Your School with permission to redistribute

7)

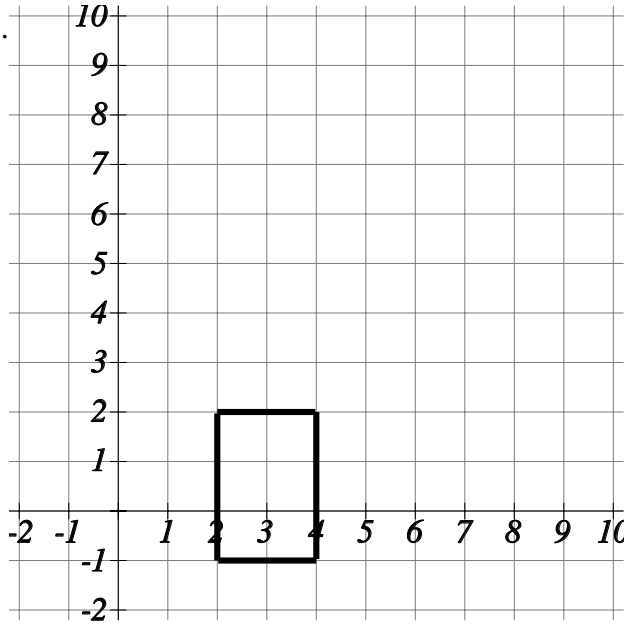

Translate the shape 5 boxes to the right and 4 boxes up.

[1]

8)

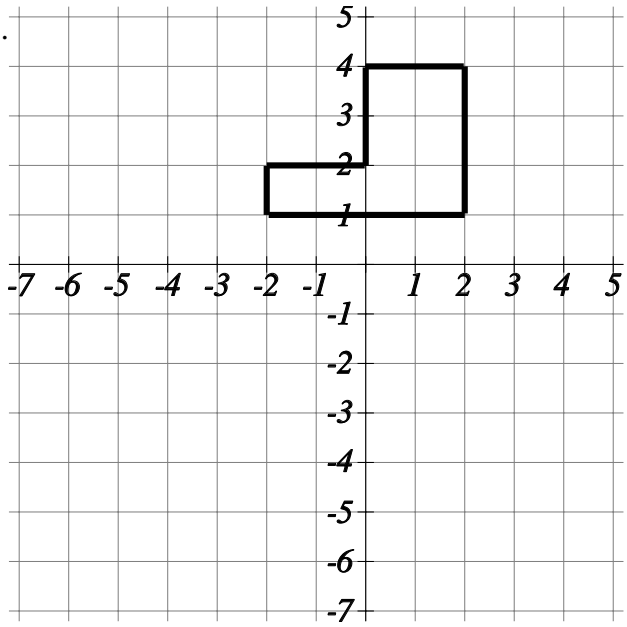

Translate the shape 4 boxes to the left .

[1]

Copyright Mathster.com 2014. Licensed by Your School with permission to redistribute

9)

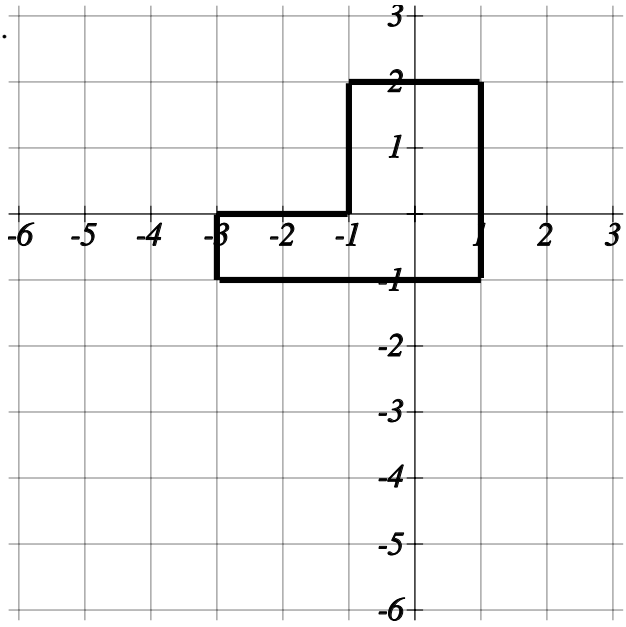

Translate the shape 4 boxes down.

[1]

10)

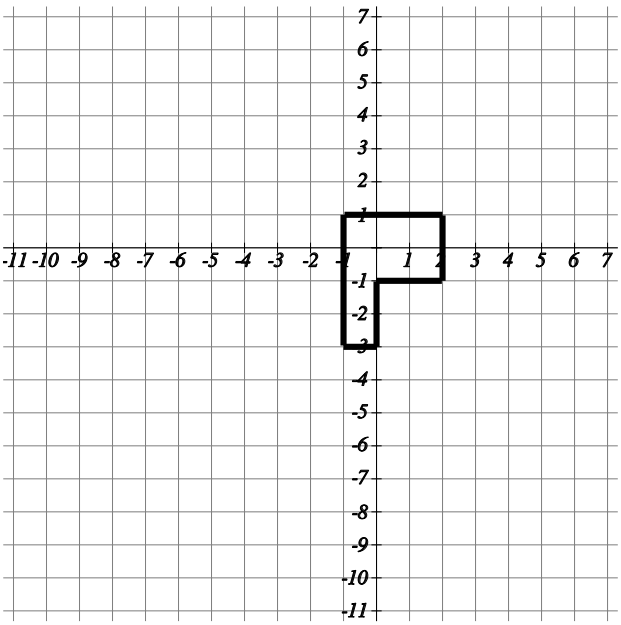

Translate the shape 4 boxes to the right and 7 boxes down.

[1]

Copyright Mathster.com 2014. Licensed by Your School with permission to redistribute

Solutions for the assessment Translation

1)

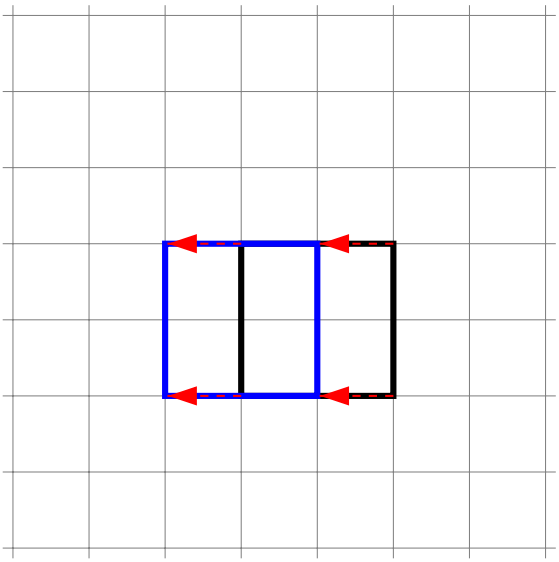

2)

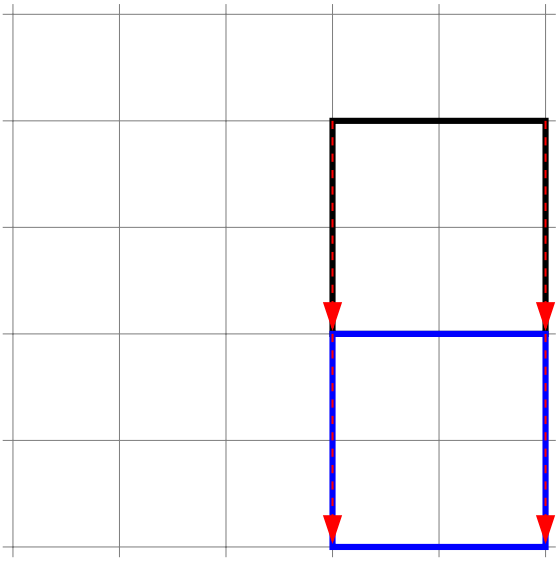

Copyright Mathster.com 2014. Licensed by Your School with permission to redistribute

3)

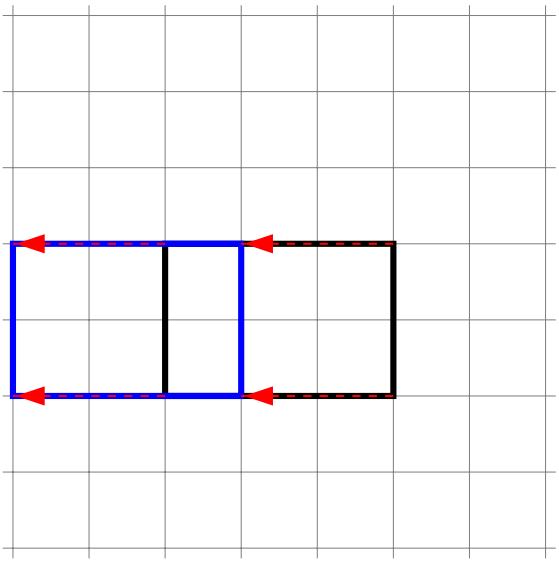

4)

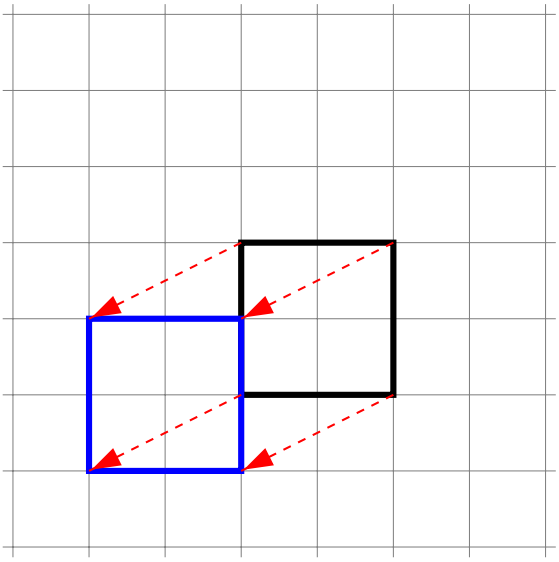

5)

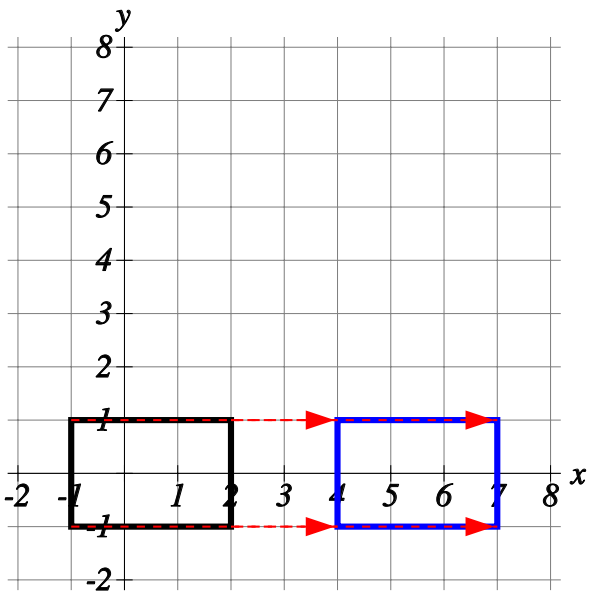

Copyright Mathster.com 2014. Licensed by Your School with permission to redistribute

6)

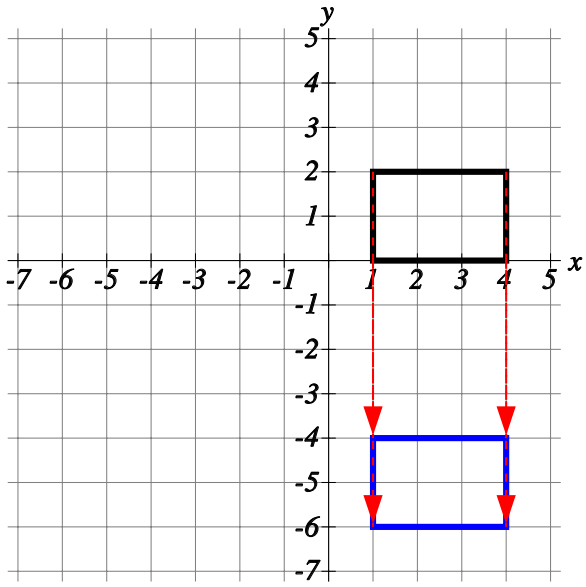

7)

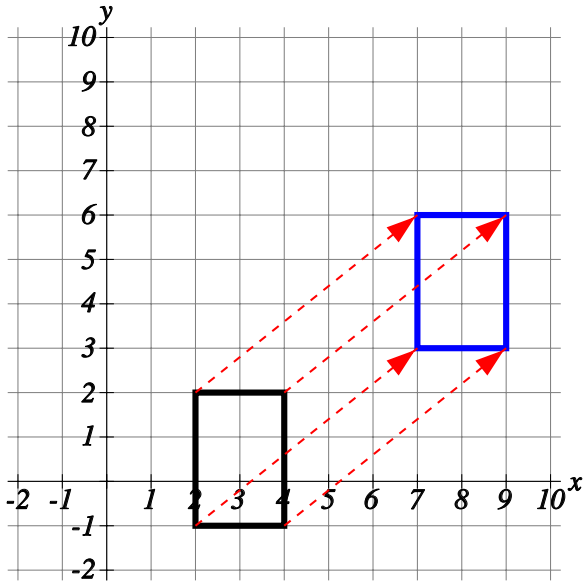

8)

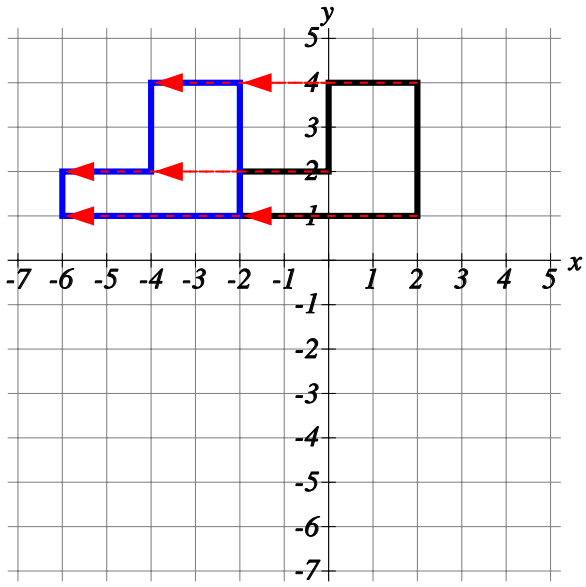

Copyright Mathster.com 2014. Licensed by Your School with permission to redistribute

9)

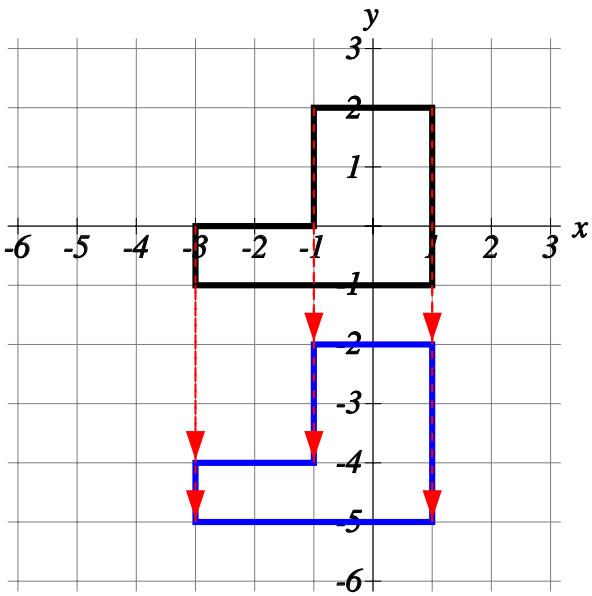

10)

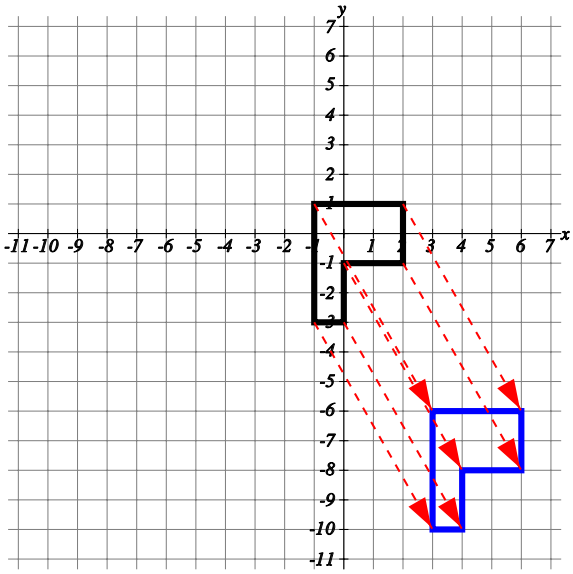

Copyright Mathster.com 2014. Licensed by Your School with permission to redistribute